BOARD QUESTION PAPER: MARCH 2023
HISTORY AND POLITICAL SCIENCE

Time: 2 Hours **Max. Marks: 40**

Note:
1. *All* activities/questions are compulsory.
2. Figures to the right indicate full marks.
3. Question Nos. 1 to 5 are based on History and Question Nos. 6 to 9 are based on Political Science.
4. It is mandatory to write a complete statement as answer in Question Nos. 1(A) and 6.
5. In Question Nos. 2(A) and 8(B) the appropriate answers are expected to be written with pen in the concept map.
6. If the answers of Question No. 1(A) and 1(B) and Question No. 6 are repeated in answer sheet, then only first attempted answer will be considered.

Q.1. (A) Choose the *correct* option from given options and complete the sentences: **[3]**

1. Louvre Museum has in its collection the much acclaimed painting of _____ by Leonardo da Vinci.
   (A) Napoleon (B) Mona Lisa
   (C) Hans Sloan (D) George II

2. Thomas Cook established a travel agency selling _____.
   (A) Handicrafts (B) Toys
   (C) Food items (D) Tourist tickets

3. Among women authors writing about women in the 19th Century, C.E. _____ was the foremost one.
   (A) Tarabai Shinde (B) Pandita Ramabai
   (C) Meera Kosambi (D) Sharmila Rege

(B) Identify the wrong pair in the following and rewrite: **[3]**

1.

	City	Library
i.	Kolkata	National Library
ii.	Delhi	Nehru Memorial Museum and Library
iii.	Hyderabad	State Central Library
iv.	Pune	Library of Asiatic Society

2.

	Thinkers	Country
i.	Karl Marx	England
ii.	Michel Foucault	France
iii.	Leopold von Ranke	Germany
iv.	Herodotus	Greece

3.

	Types of Magazine	Duration
i.	Weekly	Seven days
ii.	Bimonthly	Fifteen days
iii.	Monthly	One month
iv.	Quarterly	Two months

Target Publications

Q.2. (A) Complete the following concept map/chart (any *two*): **[4]**

1.

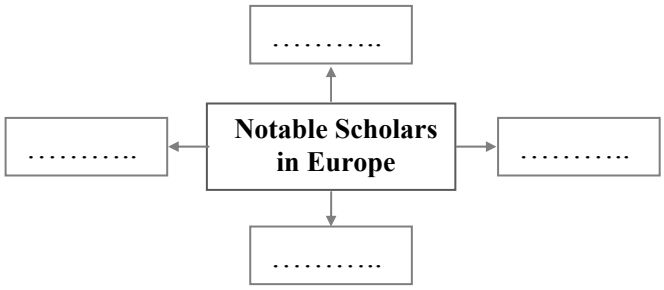

Complete the concept map:

2.

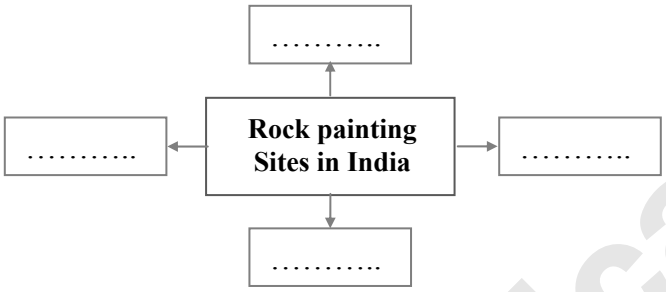

Complete the concept map:

3.

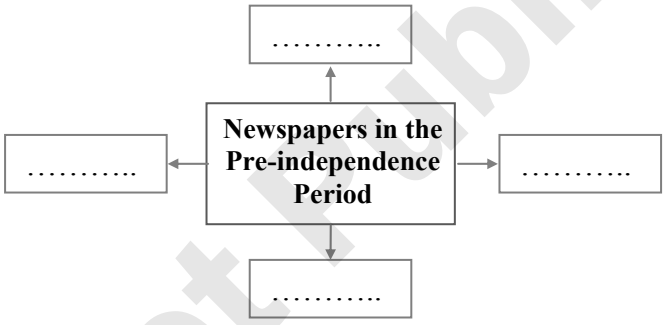

Complete the concept map:

(B) Write short notes on (any *two*): **[4]**

1. Dialectics
2. Public History
3. Marathi Theatre

Q.3. Explain the following statements with reasons (any *two*): **[4]**

1. Television is the most popular medium.
2. Bharuds composed by Saint Eknath are popular in Maharashtra.
3. Foreigners prefer to come to India to avail medical facilities.
4. Major Dhyan Chand is known as the 'Wizard of Hockey'.

Q.4. Read the following passage and answer the questions based on it: **[4]**

Sports and Greeks is a very ancient equation. The Greeks were the first to standardise the rules of sports and organise them systematically. They started sports competitions of Discus throw, Horse and Chariot Races, Wrestling and Boxing etc. The ancient event of Olympic competitions used to be held at Olympia, the ancient Greek city. To be able to participate in Olympics and be a winner is supposed to be a great honour for sports-persons.

1. In which city was the ancient Olympic competitions held? (1)
2. From which period is the relation of Sports and Greeks? (1)
3. Write in your own words about Olympic games. (2)

Target Publications

Q.5. Answer the following questions in detail (any *two*): **[6]**

1. What is Bakhar? Explain the different types of Bakhars in detail.
2. Suggest at least *six* solutions for the preservation of the sources of history.
3. What are the professional fields associated with tourism?
4. Which tasks are important in archives management?

Q.6. Choose the *correct* option from the given options and complete the statements: **[2]**

1. Which of the following laws created a favourable environment for women to secure freedom and self-development?
   (A) Right to Information Act
   (B) Dowry Prohibition Act
   (C) Food Security Act
   (D) Right to Education Act

2. In 1986, _____ came into existence.
   (A) Consumer Protection Act
   (B) Trade Union Act
   (C) Right to Information Act
   (D) Dowry Prohibition Act

Q.7. State whether the following statements are true *or* false. Give reasons for your answers (any *two*): **[4]**

1. The nature of the Constitution is seen as a living document.
2. Under special circumstances, the Election Commission holds re-elections in a particular constituency for a second time.
3. Movements do not need strong leadership.

Q.8. (A) Explain the following concepts (any *one*): **[2]**

1. National Parties
2. Corruption

(B) Do as directed (any *one*): **[2]**

1.

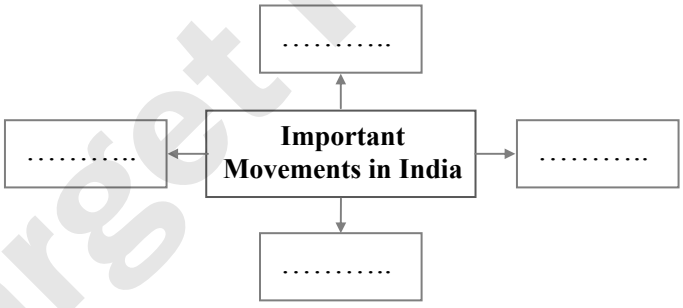

Complete the following concept map:

2.

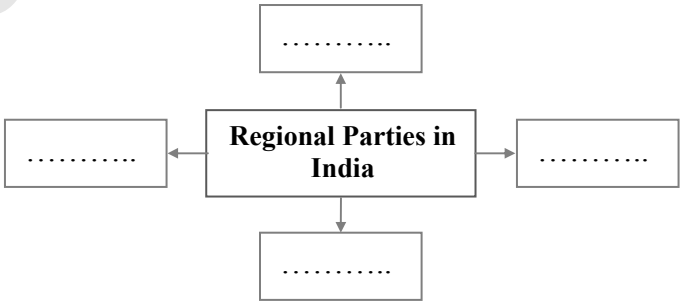

Complete the following concept map:

Q.9. Answer in brief (any *one*): **[2]**

1. What is meant by establishment of social justice?
2. What are the challenges in conducting free and fair elections?

Target Publications